Name

Ten More, Ten Less

Lesson 8

ESSENTIAL QUESTION
How can I use place value?

Let's peel out of here!

Explore and Explain

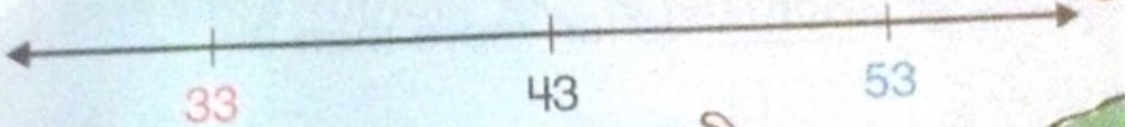

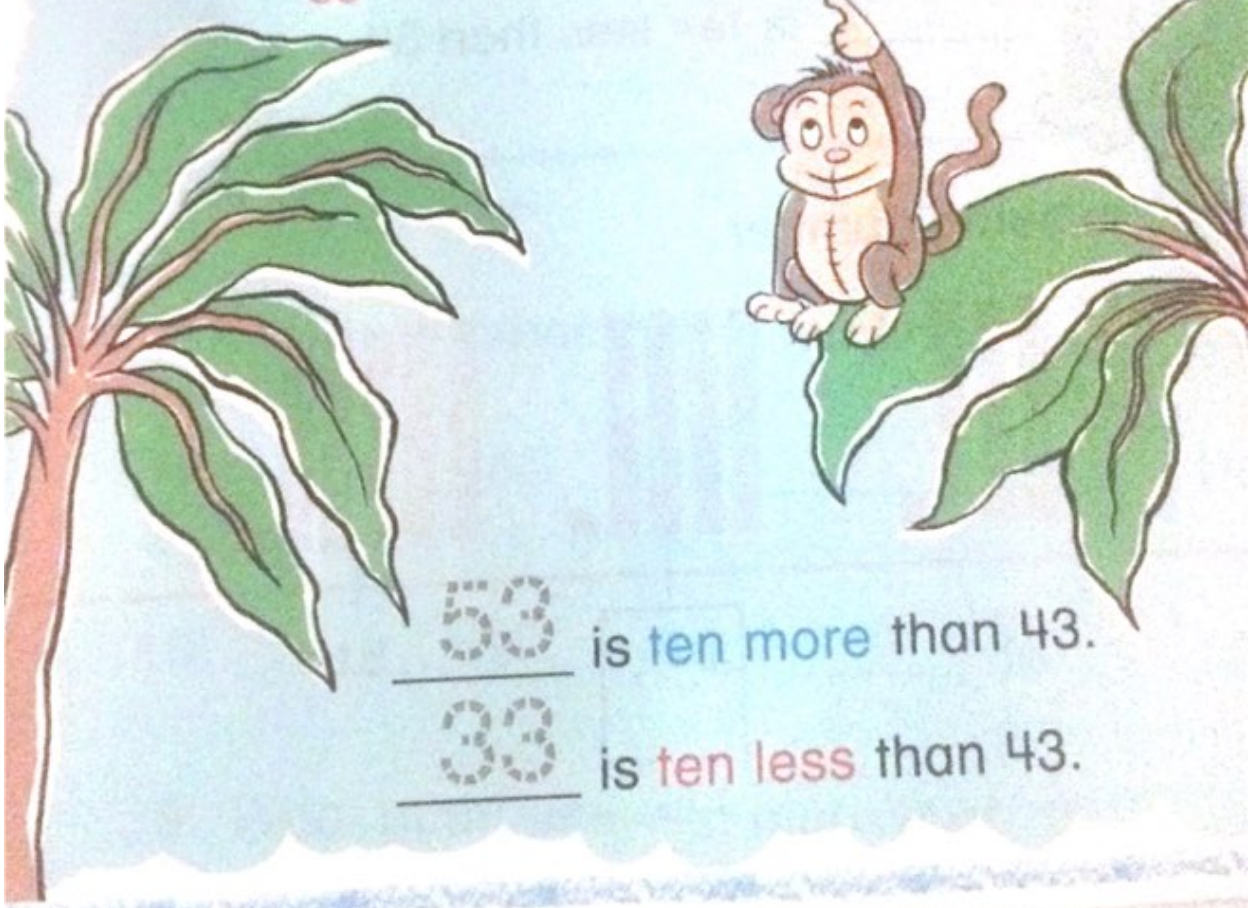

53 is ten more than 43.

33 is ten less than 43.

Teacher Directions: The monkey is pointing to the number 43. Place a counter o

See and Show

Mathematical PRACTICE

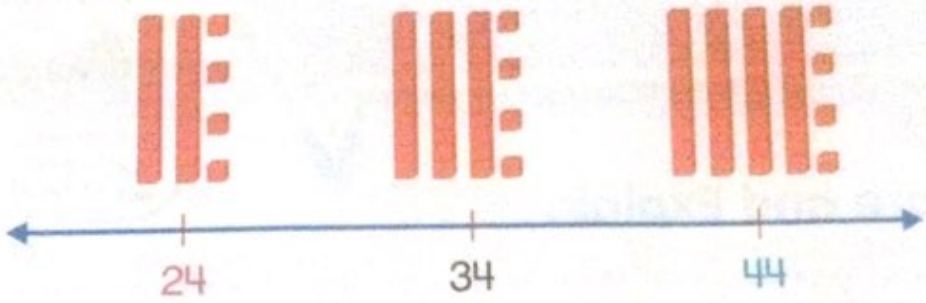

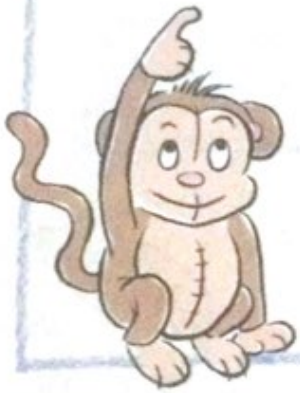

You can use mental math to find ten more or ten less than a number.

44 is ten more than 34.

24 is ten less than 34.

Write the missing number.

1.

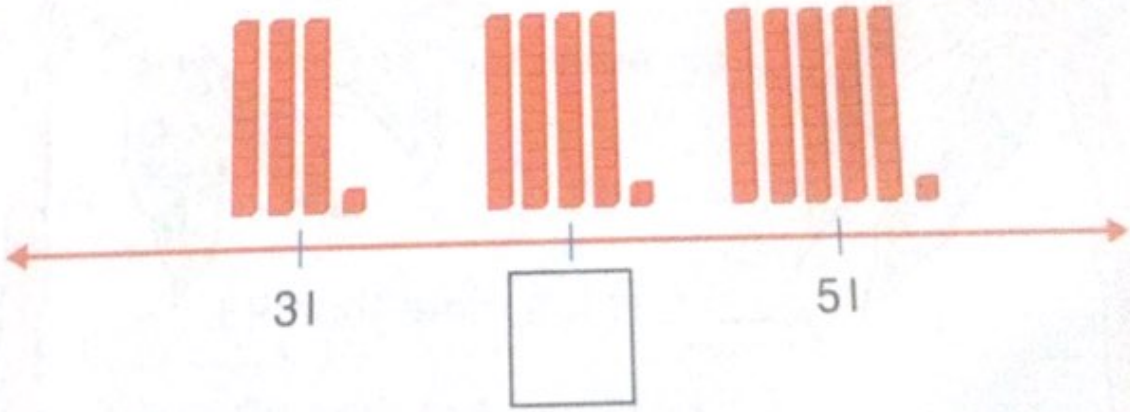

Talk Math Tell how to find what number is ten more than 62.

Name _____

On My Own

Write the missing number.

2. 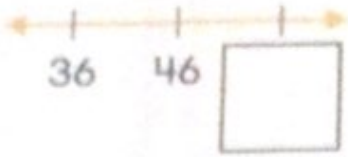

3. 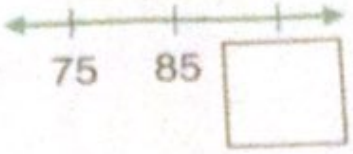

4. 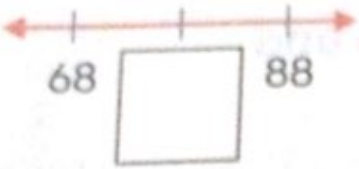

5. 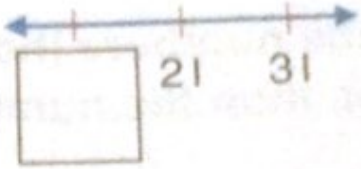

Write the number that is ten more.

6. 0, _____

7. 89, _____

8. 14, _

9. 72, _____

10. 28, _____

11. 55, _

Vrite the number that is ten less.

2. _____, 100

13. _____, 73

14. ___

;. _____, 47

16. _____, 36

17. ___

. What number is ten more than 34?